PHS 100: Practice Finding Net Force

Draw an arrow to represent the Net Force acting for each case. Also describe a situation for which the force diagram is applicable. The first one has been done for you.

1)

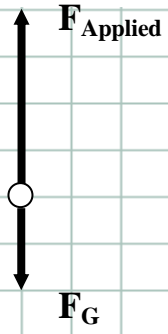

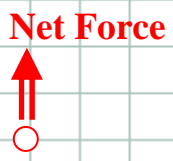

The net force from a big force up and a small force down is a small force up. This force diagram could apply to someone throwing a ball up- it would correspond to the time BEFORE the person released the ball. What would the force diagram look like after the person released the ball?

2)

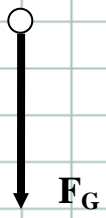

3)

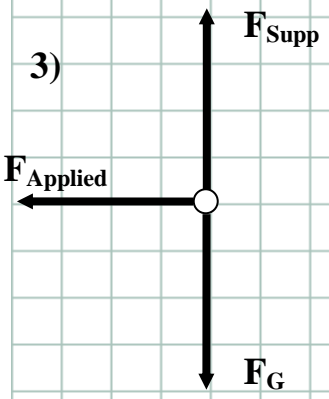

4)

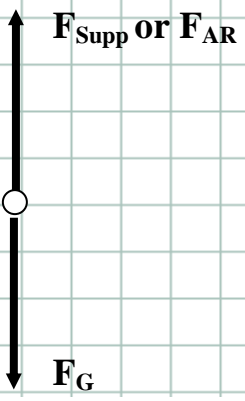

5)

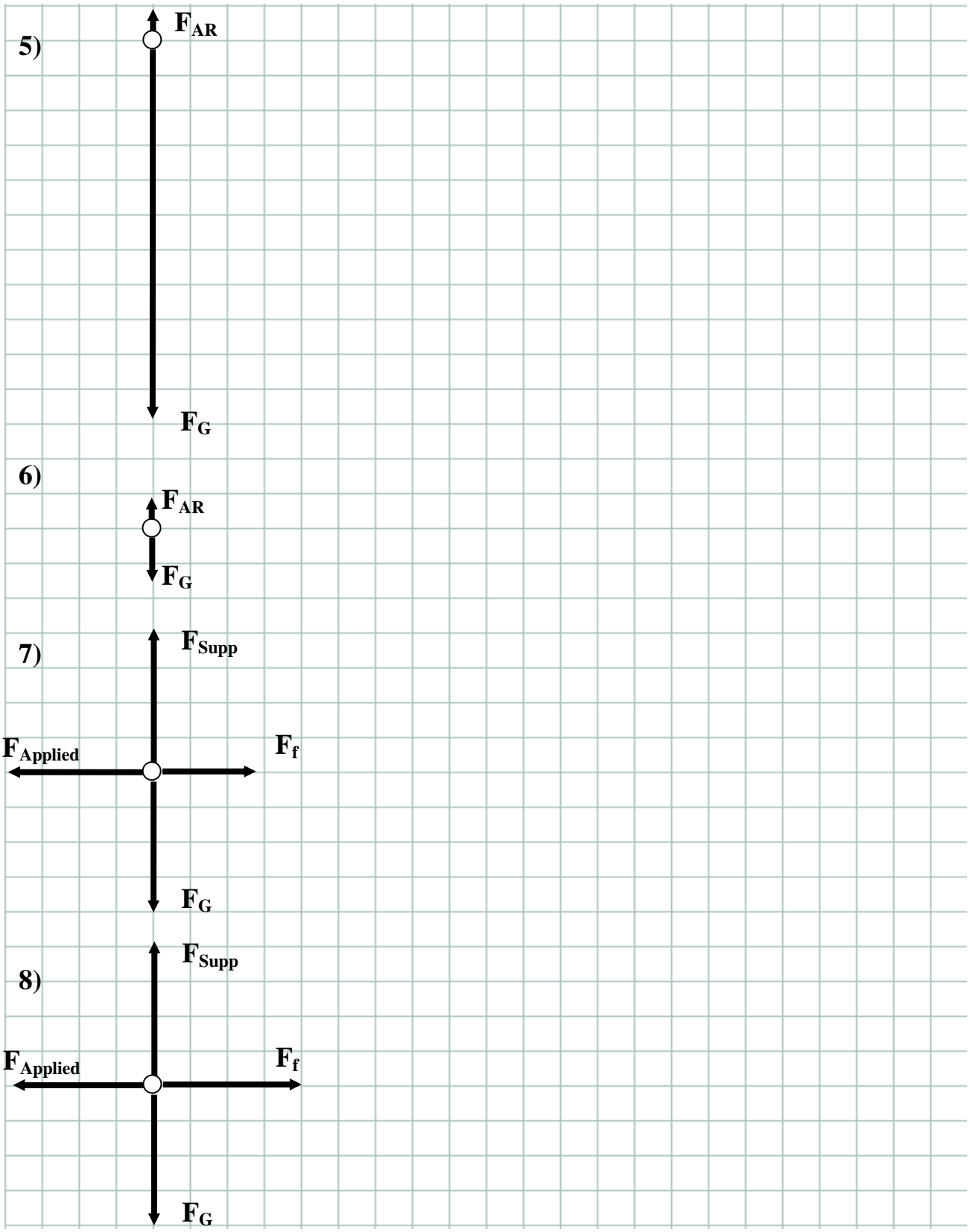

6)

7)

8)